1. UPARI BROJ I KOLIČINU.

1

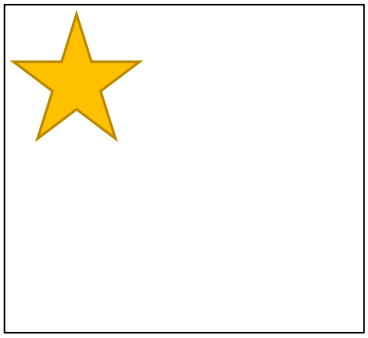

2

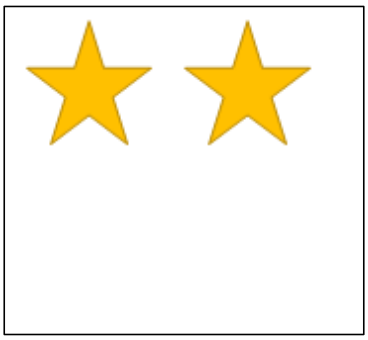

3

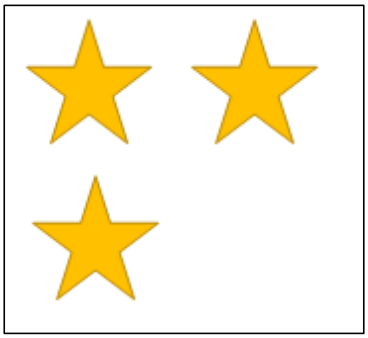

Pripremila Tihana Bešenić, mag.rehab.educ.
COO Krapinske Toplice

2. UPARI BROJ I KOLIČINU.

1

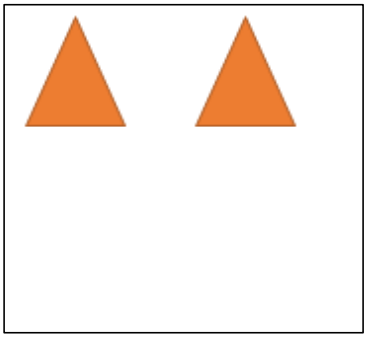

2

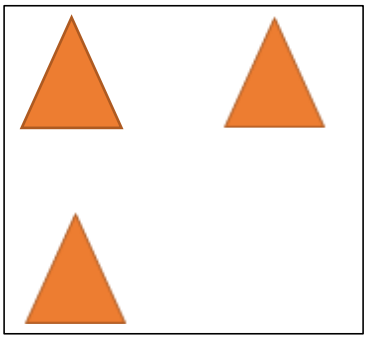

3

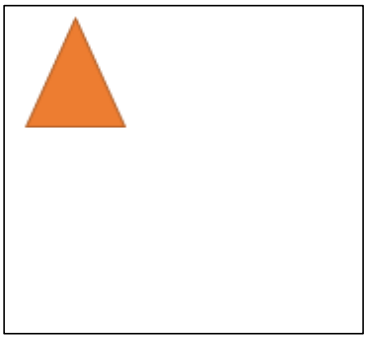

Pripremila Tihana Bešenić, mag.rehab.educ.
COO Krapinske Toplice

3.

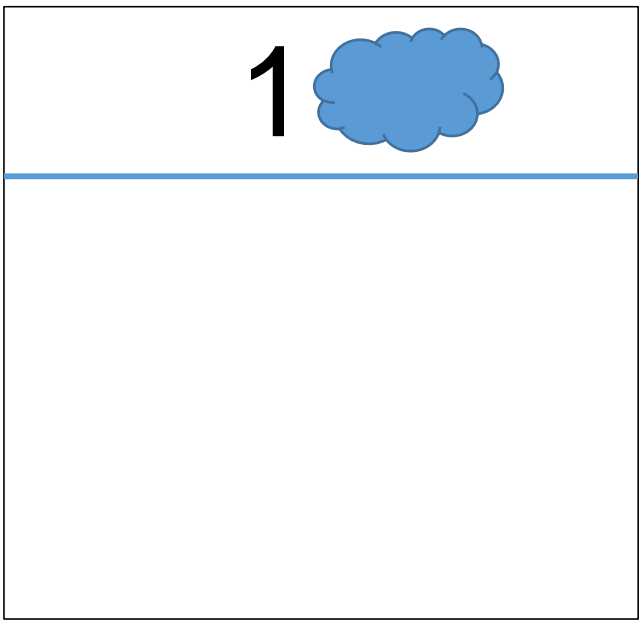

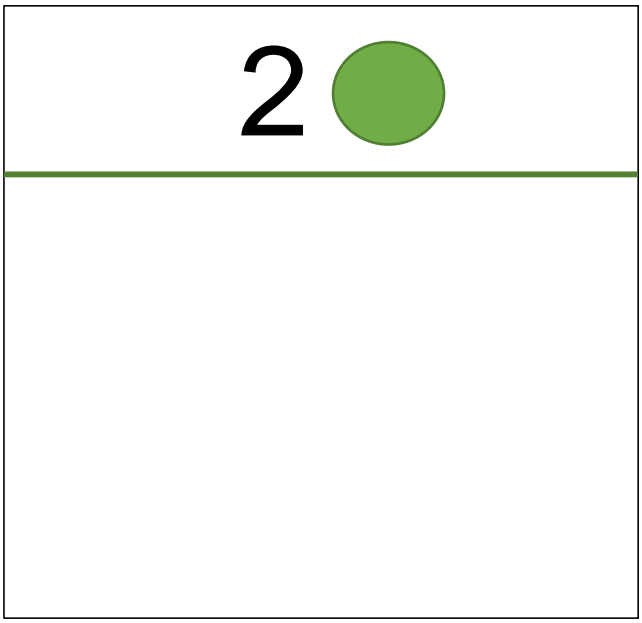

NACRTAJ KOLIČINU.

Pripremila Tihana Bešenić, mag.rehab.educ.
COO Krapinske Toplice

3 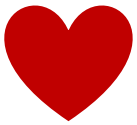

4 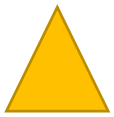

Pripremila Tihana Bešenić, mag.rehab.educ.
COO Krapinske Toplice

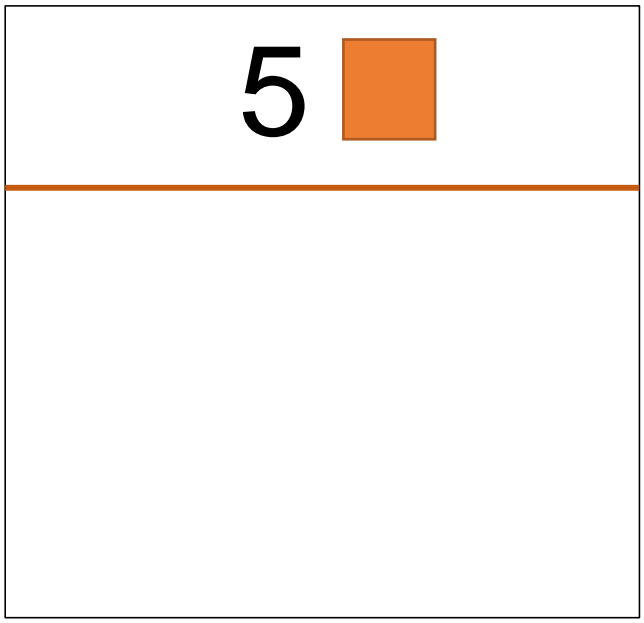

Pripremila Tihana Bešenić, mag.rehab.educ.
COO Krapinske Toplice

4.

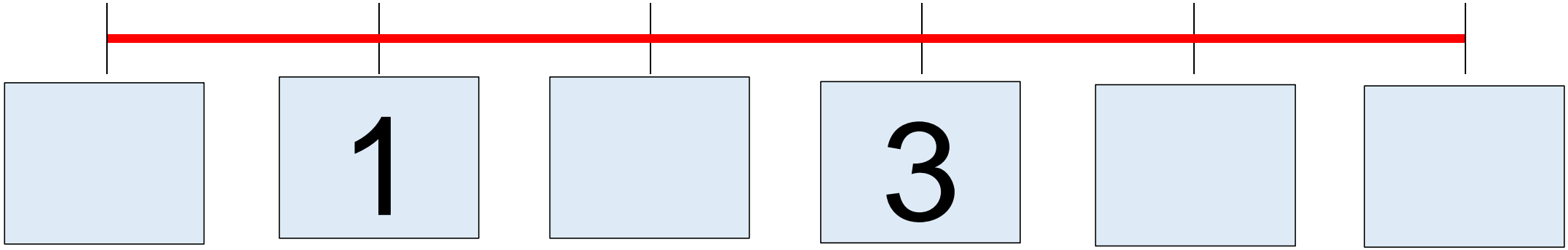

NA BROJEVNU CRTU UPIŠI BROJEVE KOJI NEDOSTAJU.

Pripremila Tihana Bešenić, mag.rehab.educ.
COO Krapinske Toplice